I am learning to find quarters.

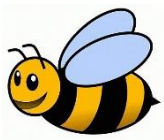

Shade these shapes to show quarters.

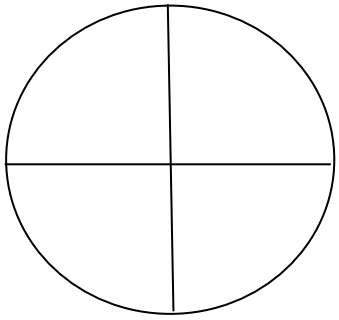

Shade 1 quarter

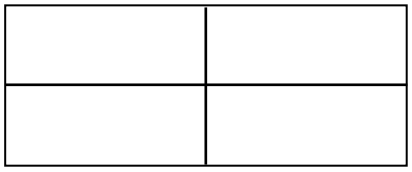

Shade 2 quarters

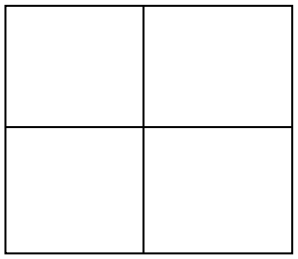

Shade 3 quarters

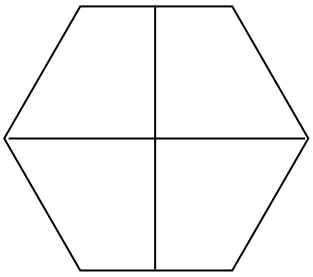

Shade 1 quarter

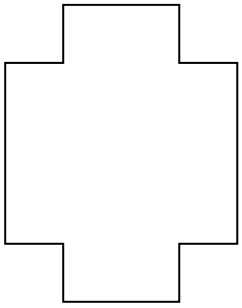

Shade 1 quarter

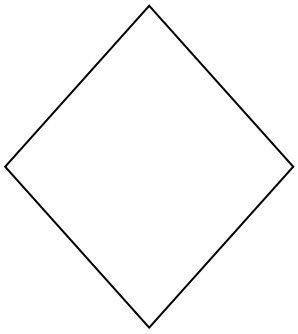

Shade 1 quarter

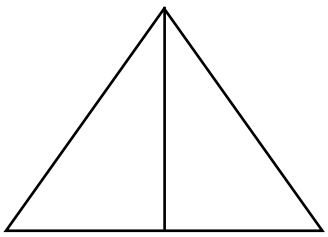

Can you shade a quarter of this shape? Explain your answer.