Easter Basket Weight Measurement

I can measure and record weight in grams. (ACMMG084)

Read the scales of each Easter basket and record the weight.

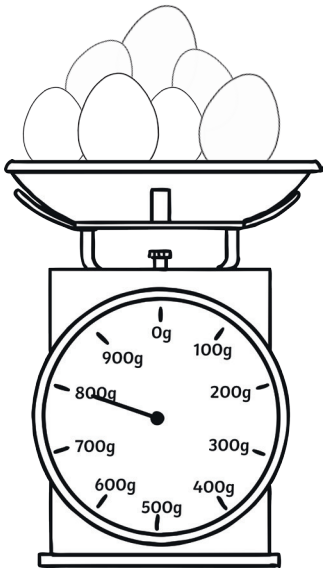

a. _____

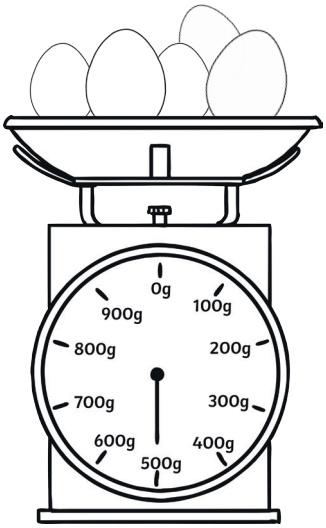

b. _____

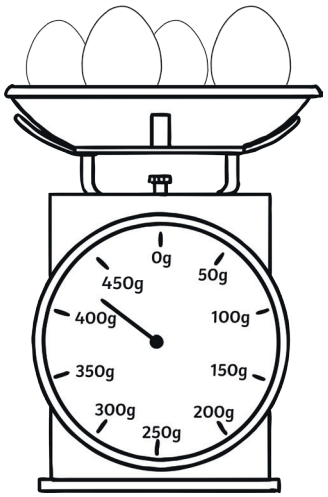

c. _____

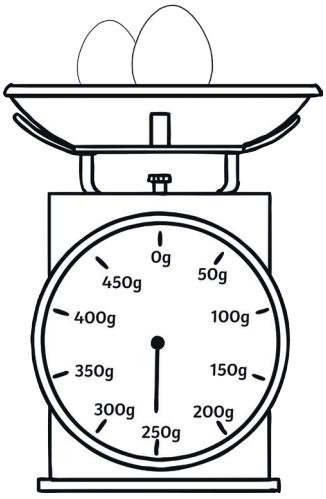

d. _____

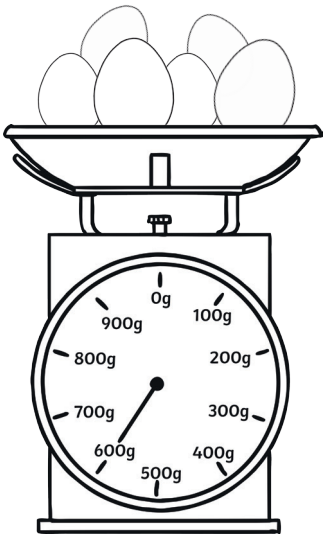

e. _____

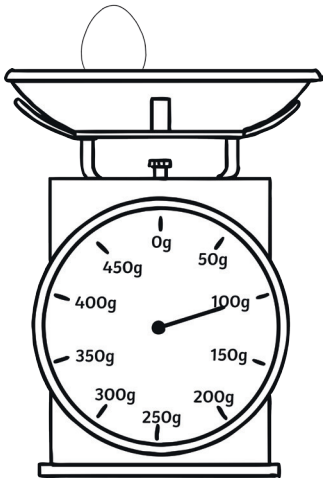

f. _____

Order the Easter baskets from lightest to heaviest.

lightest _____ _____ _____ _____ _____ _____ heaviest

Easter Basket Weight Measurement **Answers**

A. **800g**

B. **500g**

C. **425g**

D. **250g**

E. **600g**

F. **100g**

Order the Easter baskets from lightest to heaviest.

F, D, C, B, E, A