Wednesday 20th May

Task 1

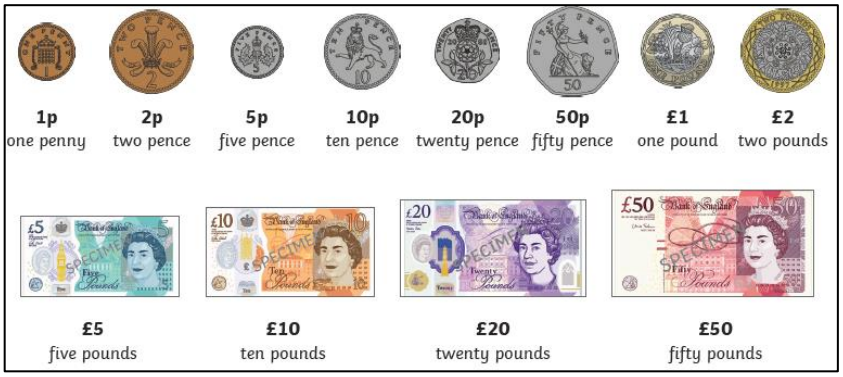

Agree or disagree?

20p is a copper coin.

£10 note is an orange note.

£2 coin has 2 colours on it

£20 note is blue.

Task 2

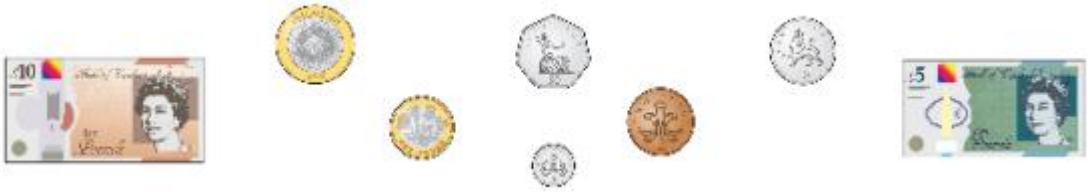

How much money do I have altogether?

Task 3

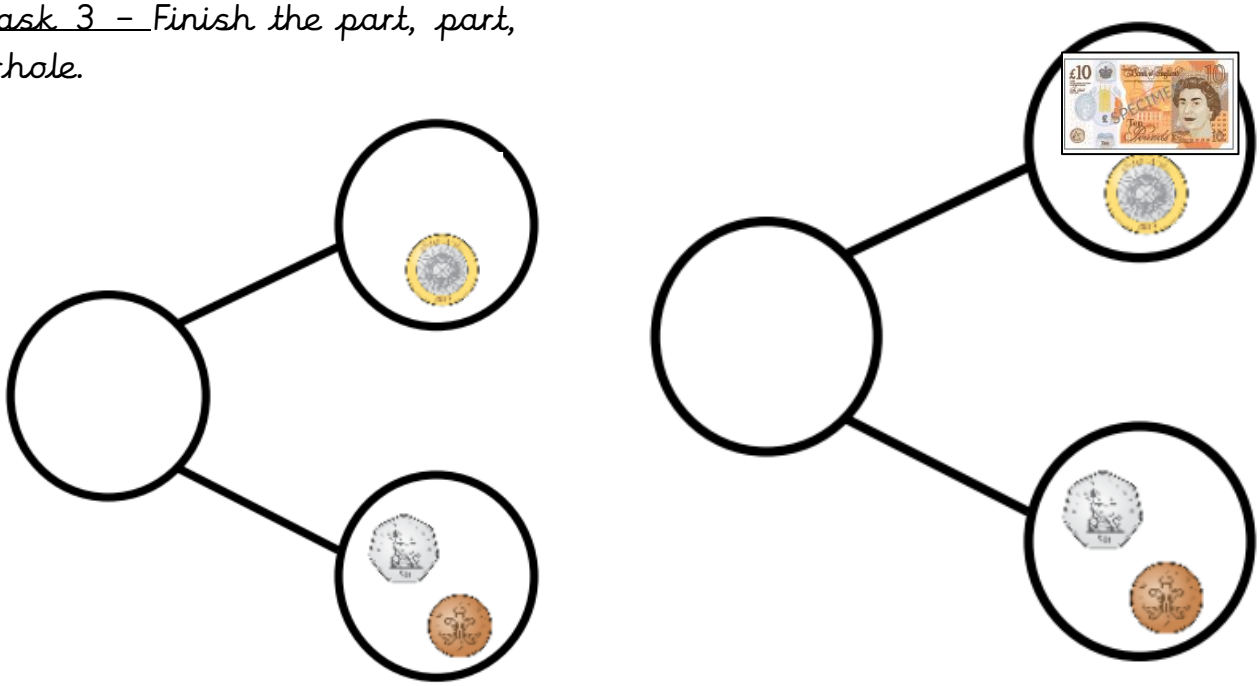

– Finish the part, part, whole.

Task 4 – fill in the gaps to make these money statements correct!

£10 + £5 + 50 p = £_____ and _____p

£20 + £2 + 10 p + 10 p + 2 p = £_____ and _____p

£5 + £___ + 50 p + 20 p + 20 p + 1 p = £10 and ____p

Task 5-

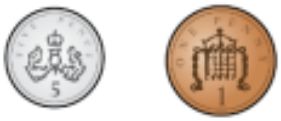

Mo thinks he has 51p. Explain his mistake.