Tuesday 2nd June Fractions!

Task 1

Circle half the cakes.

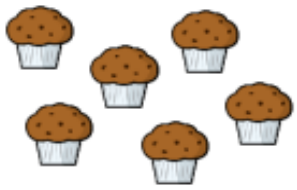

Circle half the triangles.

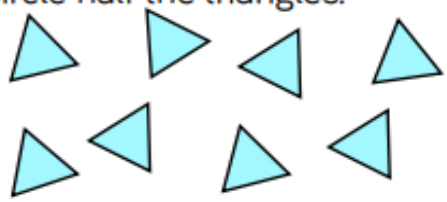

Task 2 – fill in the blanks, use objects from around the house to help you!

$\frac{1}{2}$ of 4 = ☐ $\frac{1}{2}$ of 40 = ☐

$\frac{1}{2}$ of 6 = ☐ $\frac{1}{2}$ of 60 = ☐

$\frac{1}{2}$ of 8 = ☐ $\frac{1}{2}$ of 80 = ☐

Task 3

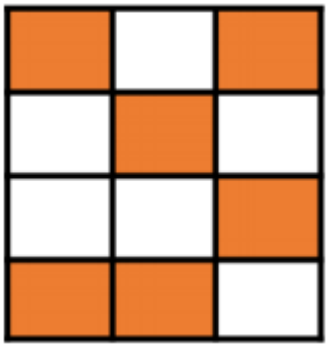

Dora is asked to shade half of her shape. This is what she shades. Is she correct? Explain why.

Task 4

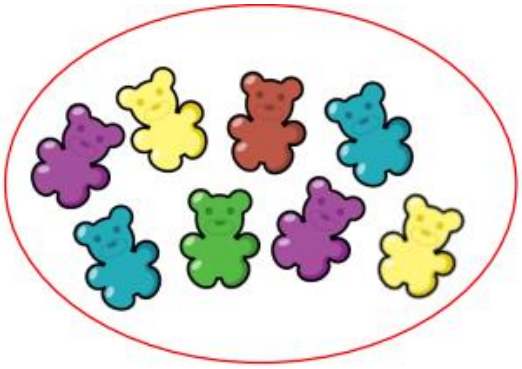

Annie has some gumy bears, she circles half of them. How many gummy bears did she have at the start?

Task 5 I am thinking of a number. Half of my number is more than 10 but less than 15. What could my number be?