Wednesday 10th June – Direction and Position.

Task 1

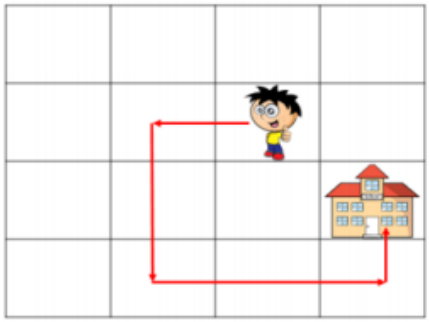

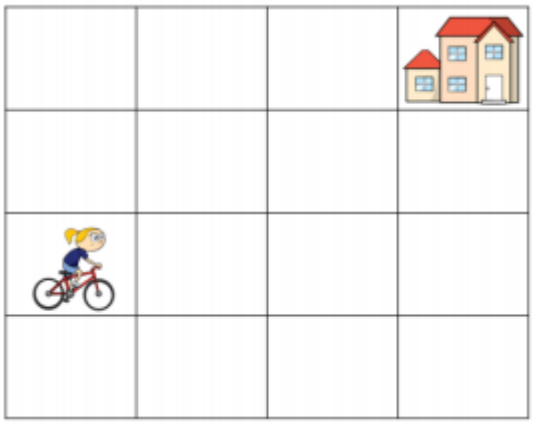

Describe the route Dennis takes to school. You will need to use language such as forward, left, right, clockwise or anticlockwise.

Task 2 Draw the route on the map.

Forward 1 square. Turn left. Forward 1 square, quarter turn anticlockwise. Forward 1 square. Make a quarter turn clockwise. Forward 1 square. Make a three quarter turn anti-clockwise. Forward 3.

Task 3

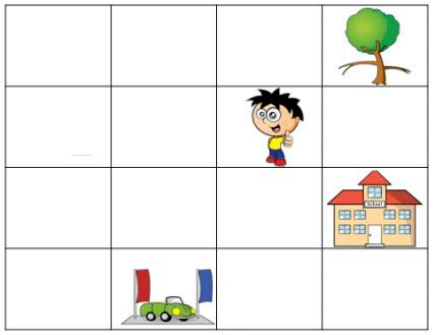

Write directions for Dennis to get to each place on the map.

Task 4

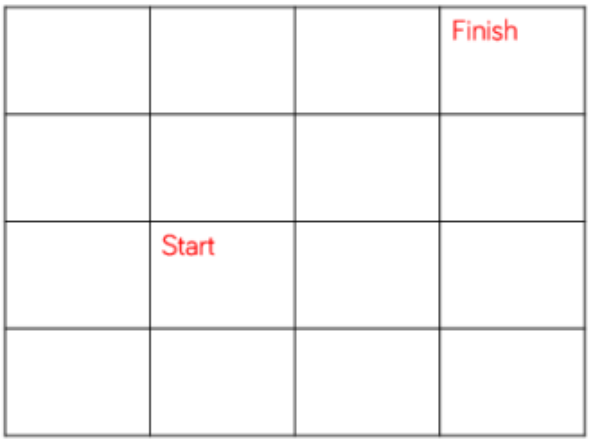

How many different routes can you find to get from start to finish. Use the words 'forwards', 'backwards', 'clockwise', 'anti-clockwise' and 'quarter turn'.

Task 5

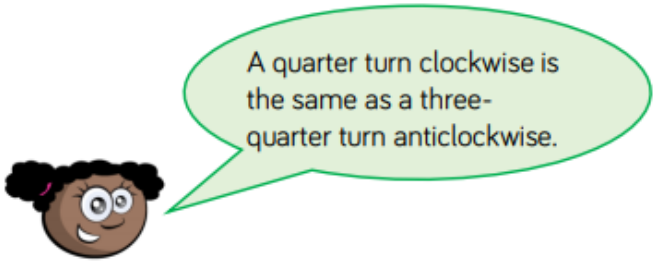

Is Whitney correct? Convince me.