MILD

Calculate the perimeter of these shapes:

A)

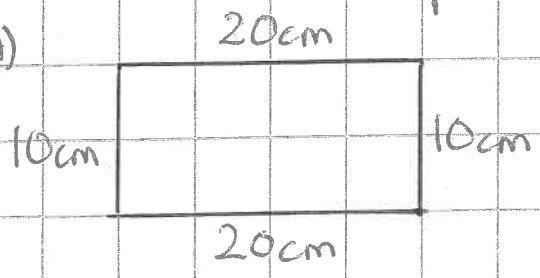

B)

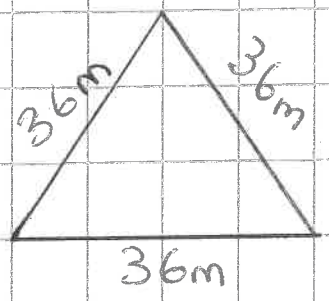

C)

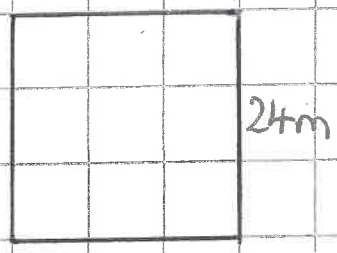

D)

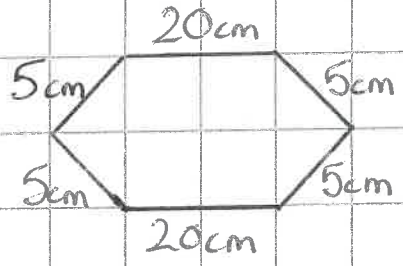

Measure these shapes to find the perimeter:

E)

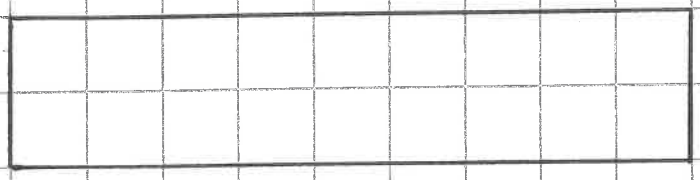

F)

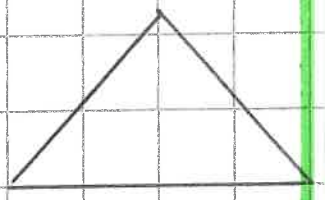

G)

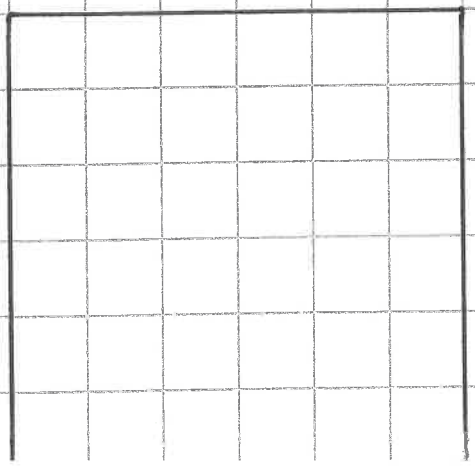

H)

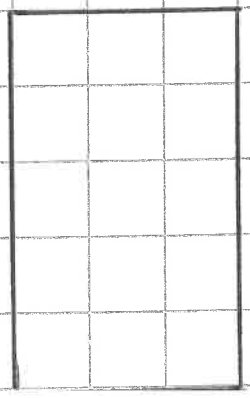