to solve an addition number sentence by combining two groups of objects.

Touch the numicon tile

Say how many it is worth

Count on from that number

Find the total

9

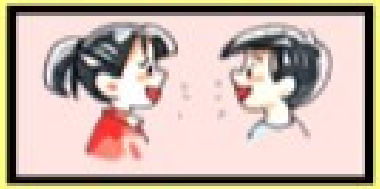

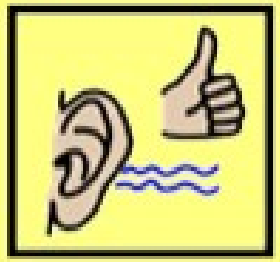

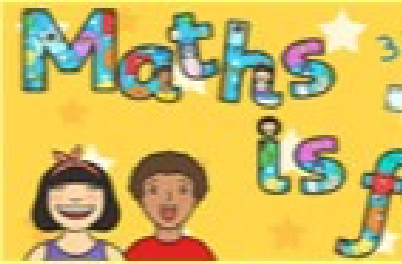

FQ

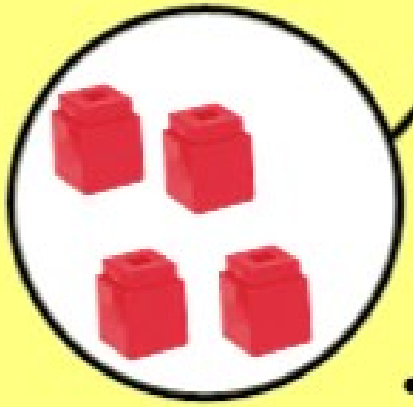

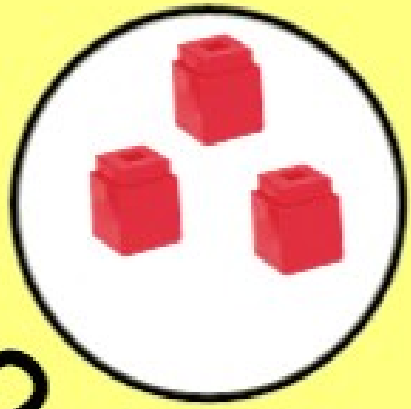

Is this correct?

oming to solve an addition number sentence by combining two groups of objects.

ebar to:

- Touch the numicon tile
- Say how many it is worth
- Count on from that number
- Find the total

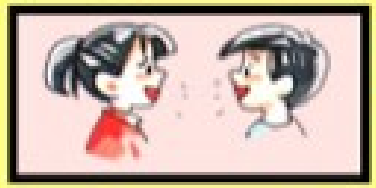

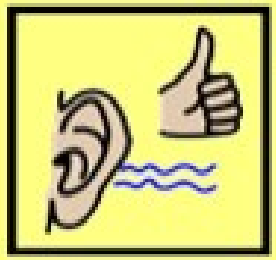

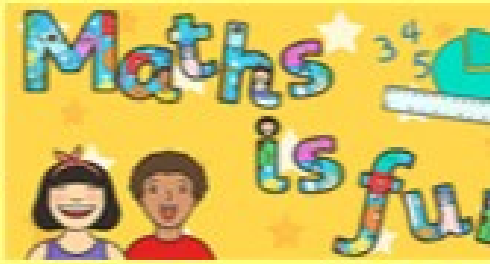

Teach

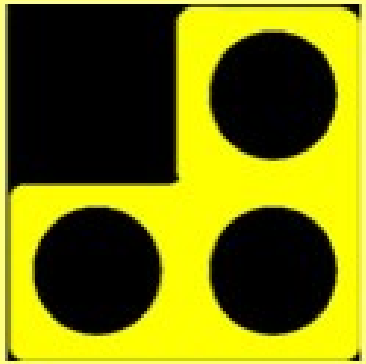

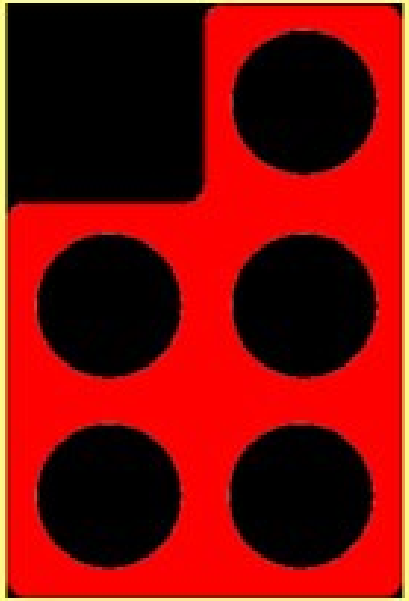

Count each numicon. Write the number down. Now count all of them together. What is the answer?

tice number sentence by combining two groups of objects.

numicon tile

any it is worth

rom that number

tal

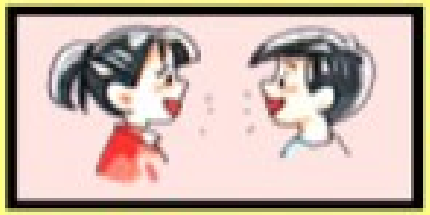

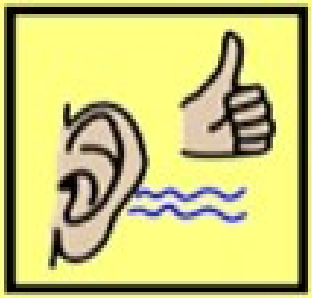

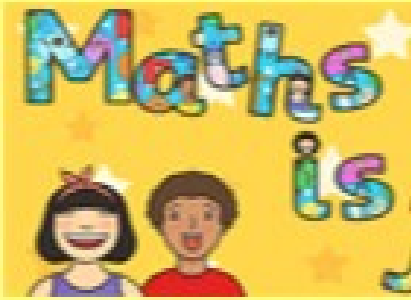

Teach

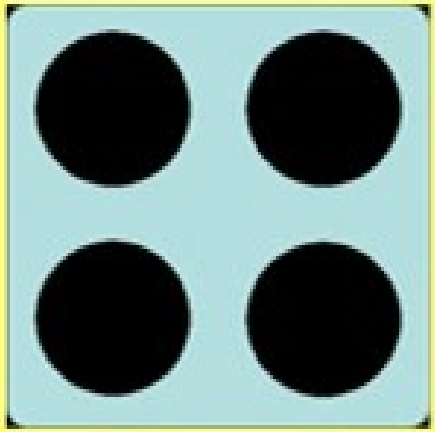

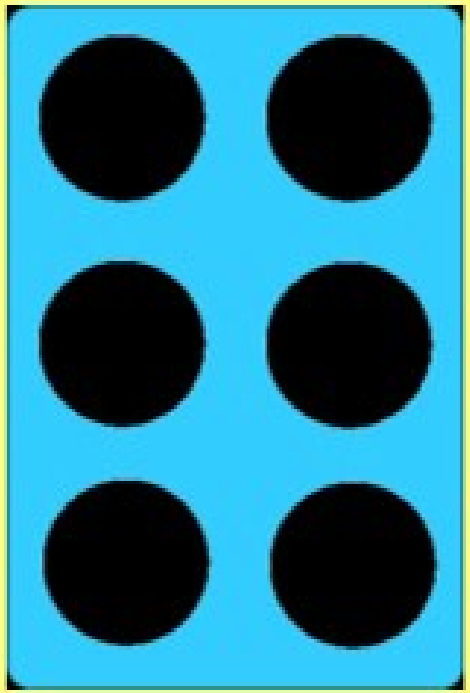

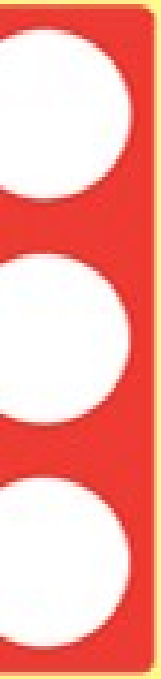

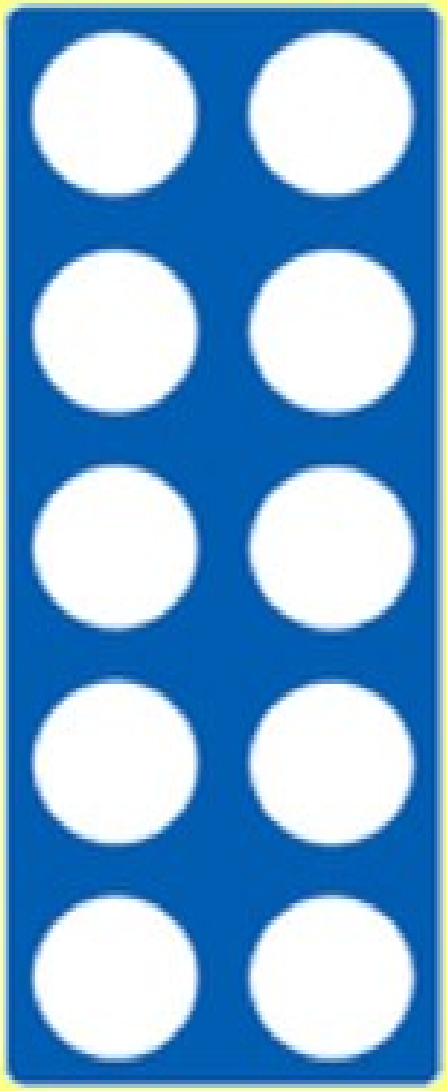

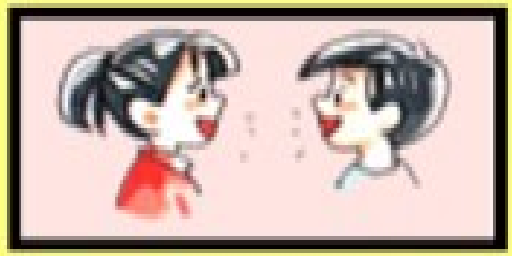

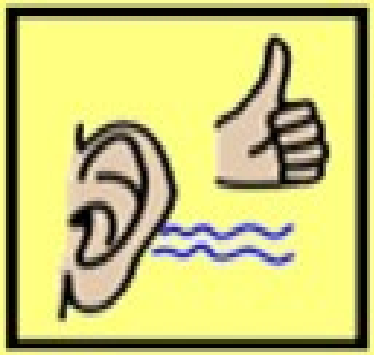

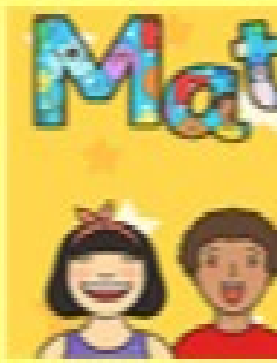

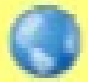

Now try this one!

by combining two groups of objects.

_____+_____=_

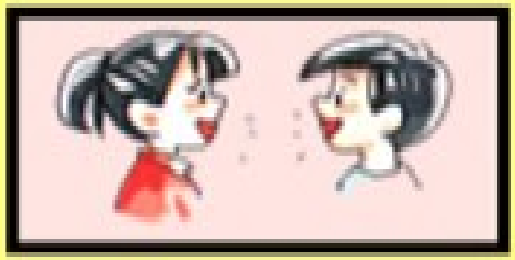

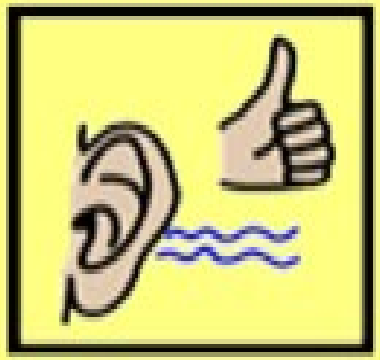

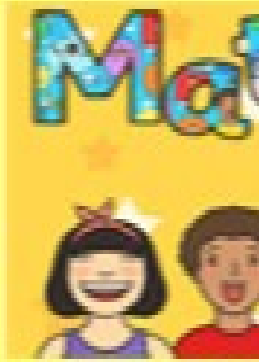

by combining two groups of objects.

u add the groups together?

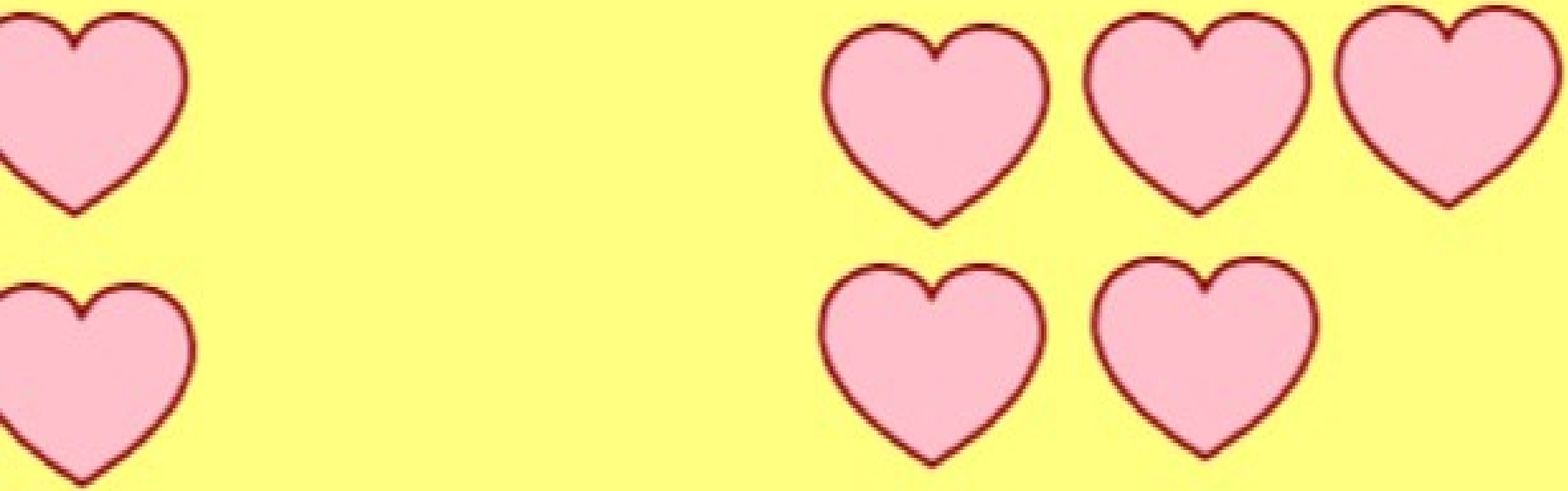

the number sentence.